SMALL FISH, BIG FISH

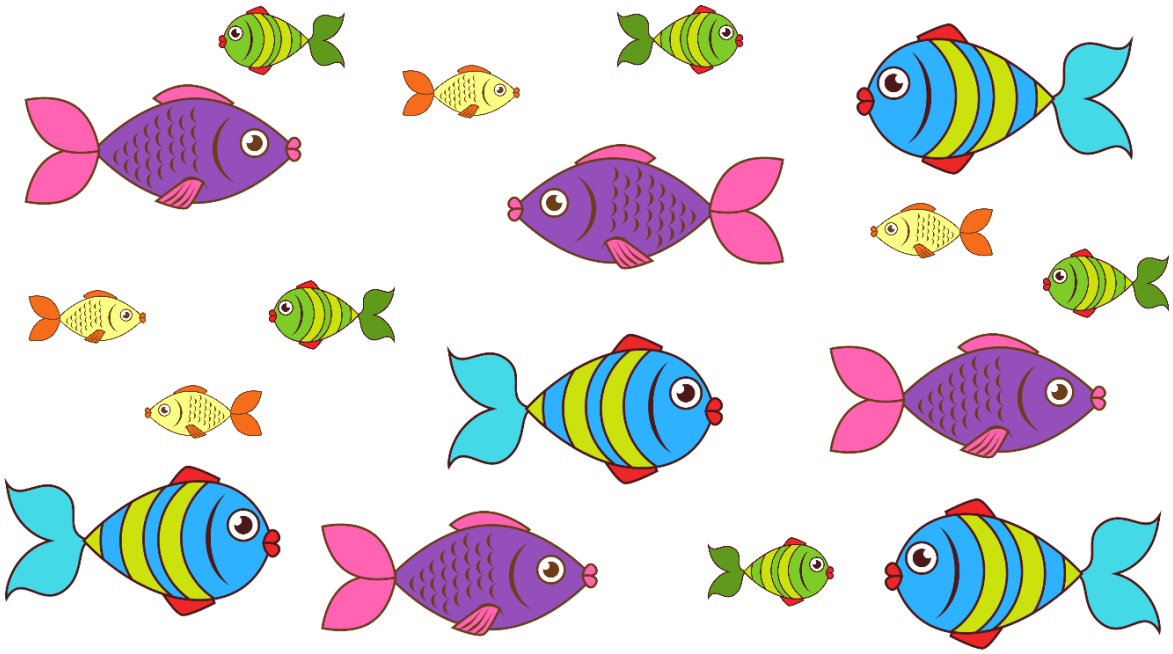

DIRECTIONS: COUNT THE NUMBER OF BIG FISH AND SMALL FISH AND WRITE THE NUMBER IN THE BOXES.

SMALL FISH

BIG FISH

©Copyright Art Craft And Fun | https://artcraftandfun.com/ |For Personal and School use only! You may not alter, copy or upload these files online.

COUNTING ON THE FARM

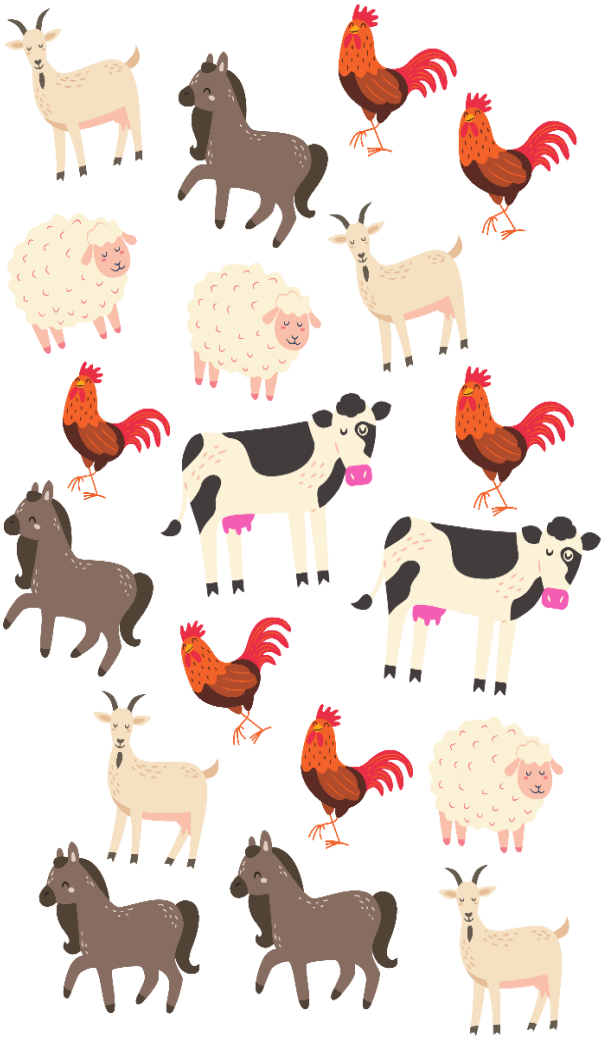

Let's find out how many animals Farmer Tom has!

Chickens

Horses

Sheep

Cows

Goats

_____ ANIMALS

©Copyright Art Craft And Fun | https://artcraftandfun.com/ |For Personal and School use only! You may not alter, copy or upload these files online.

Counting Fun With The Dinosaurs

COUNT THE SPOTS!

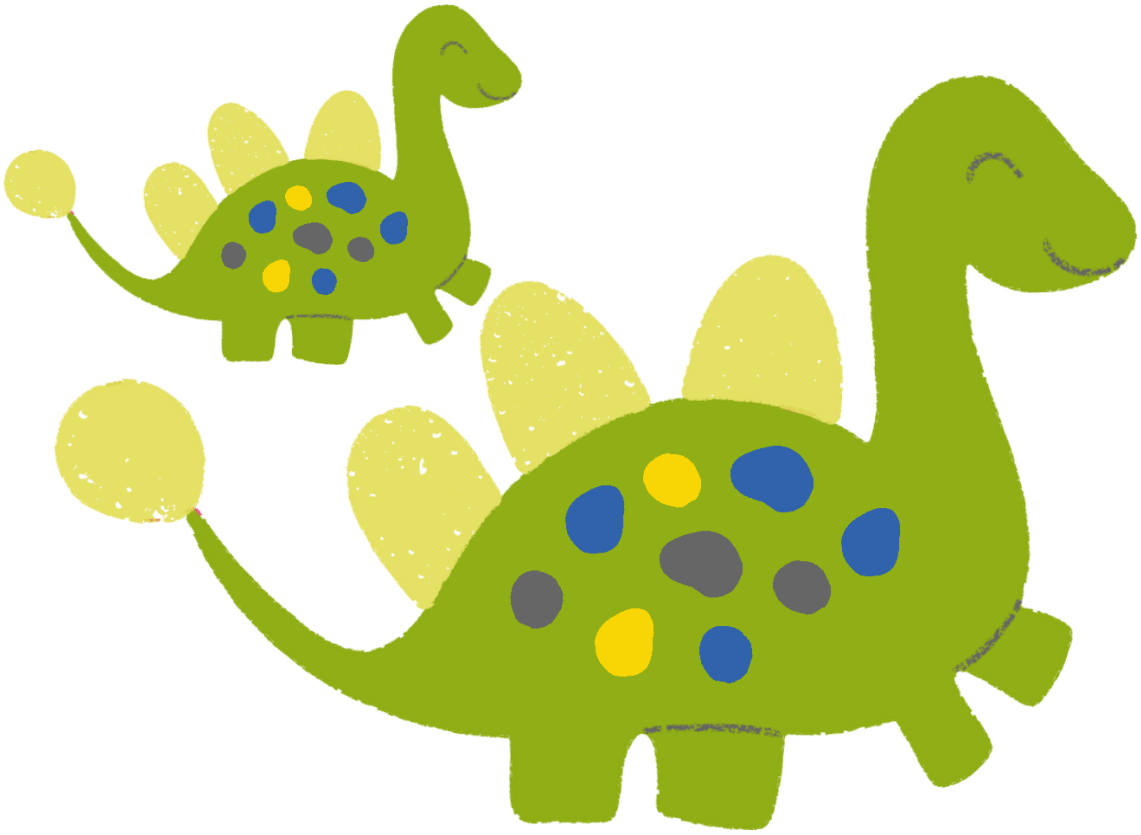

Count the grey, blue, and yellow spots on this dinosaur! Write how many each of them are, then write the total number on the blank.

Grey _____ Yellow: _____ Blue: _____

Total: _____

©Copyright Art Craft And Fun | https://artcraftandfun.com/ |For Personal and School use only! You may not alter, copy or upload these files online.